Diatonic Modes

Name: _____

Write the following scales using accidentals (no key signatures), ascending only:

1.

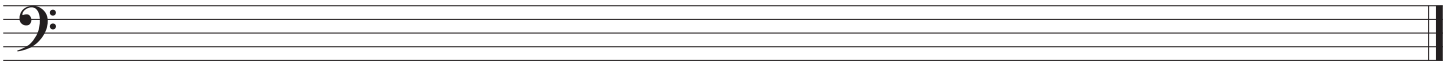

F Dorian

2.

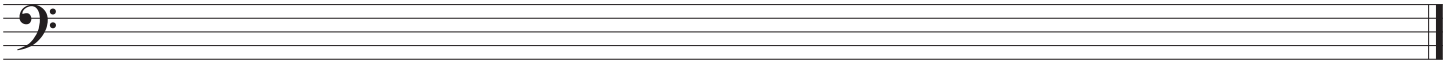

D Mixolydian

3.

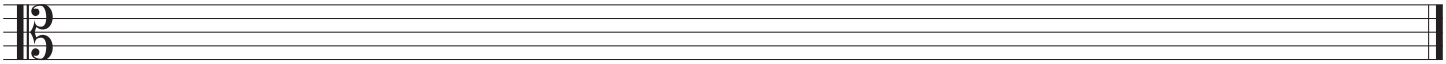

C Phrygian

4.

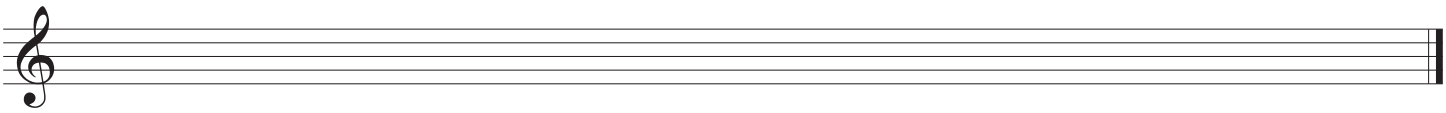

Ab Lydian

5.

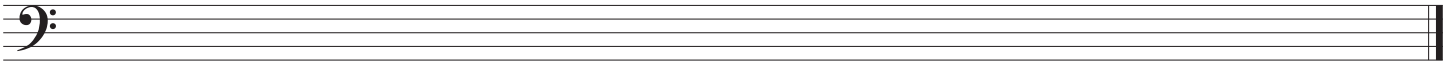

F# Ionian

6.

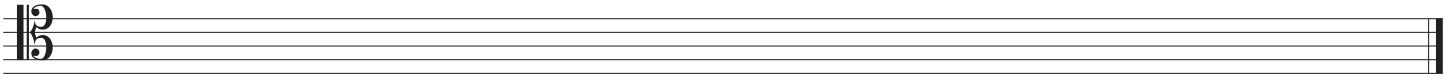

A Locrian

7.

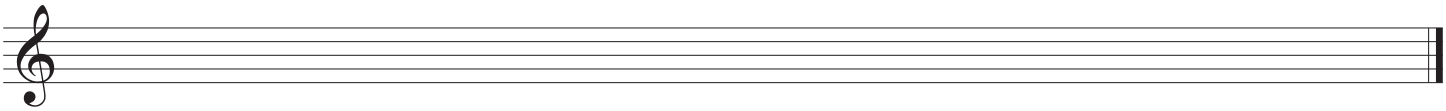

D# Phrygian

8.

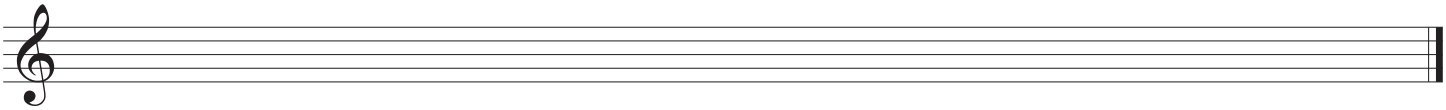

C Aeolian

Kyle Gullings. © 2020. CC BY–SA 4.0. Open Music Theory.